FLAMBARDS
HELSTON · CORNWALL

NATIONAL REGISTRATION

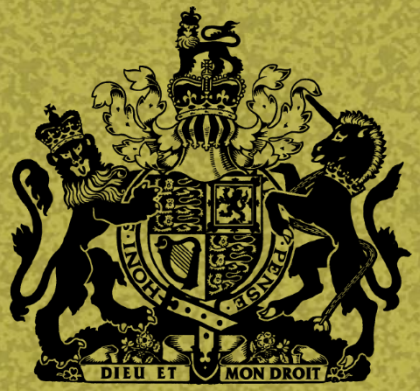

IDENTITY CARD

UNDER SIXTEEN YEARS

NAME:

FLAMBARDS
HELSTON · CORNWALL

Find **Riddaway's** Store.

Why is it currently closed for business?

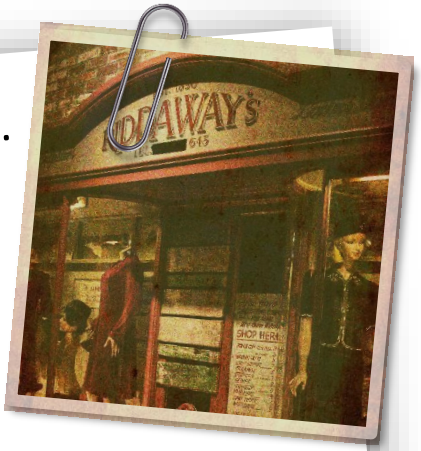

Refer to the sign in the shop window.

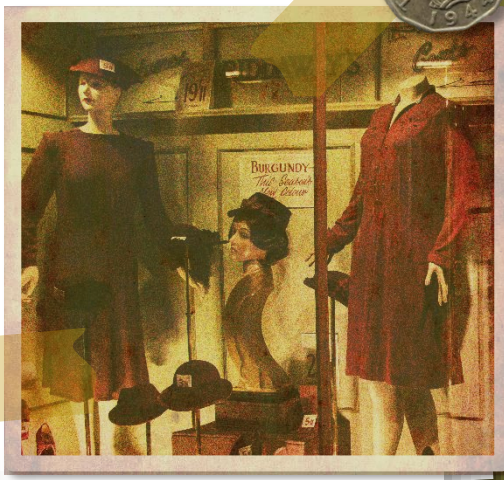

How many coupons would you have for a whole year?

Use these pages to sketch or gather other ideas...

In what ways could you use these letters to improve the letter that you wrote?

Are there any items that you wouldn't be able to get using your coupons?

What combinations of items would you choose to get with your yearly clothing ration?

How many coupons would you need to buy a whole outfit?

In old money (before decimalisation)
'd' meant one penny.
There are 4 farthings to a penny,
12 pennies in a shilling,
and 20 shillings in a pound.
How many pennies are in 1 pound of old money?

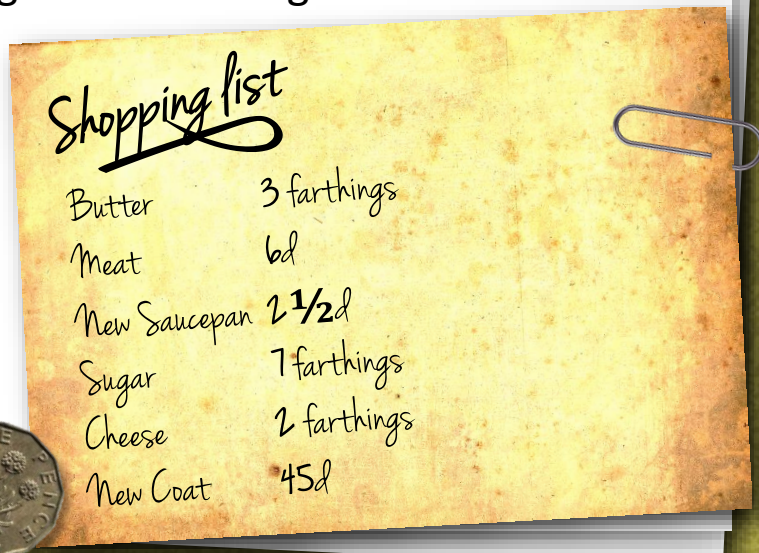

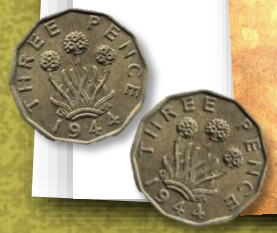

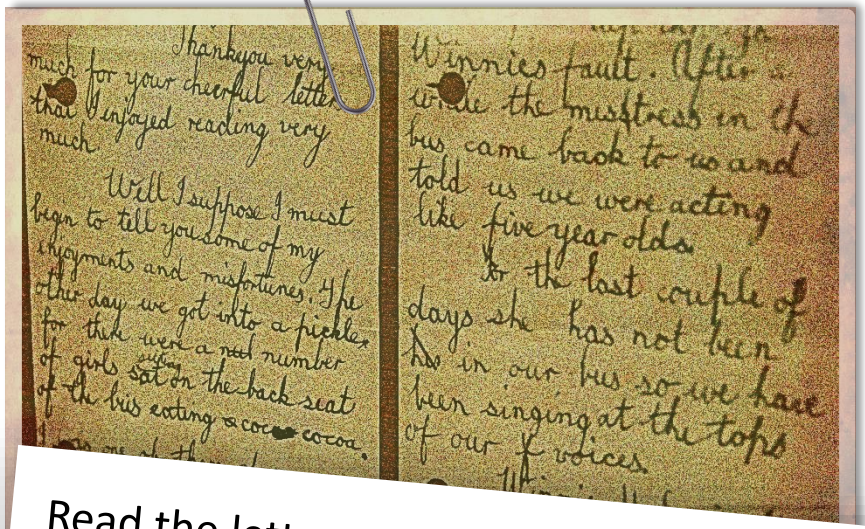

How much change would there be from 1 pound of old money if you bough the following items?

Thankyou very much for your cheerful letter that I enjoyed reading very much.
Well I suppose I must begin to tell you some of my enjoyments and misfortunes. The other day we got into a pickle for there were a ~~not~~ number of girls ~~sitting~~ sat on the back seat of the bus eating a coc~~o~~ cocoa.
Winnies fault. After while the mistress in the bus came back to us and told us we were acting like five year olds.
For the last couple of days she has not been in our bus so we have been singing at the tops of our ~~f~~ voices.

Read the letters written by children evacuated to Cornwall during World War II.

Note your thoughts and feelings…

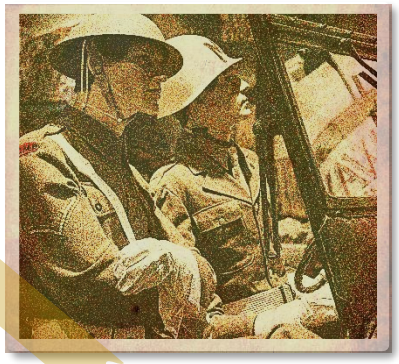

Using the Enigma Machine, British Intelligence has intercepted an important message.

A	B	C	D	E	F	G	H	I
O	D	K	F	I	L	M	R	E

J	K	L	M	N	O	P	Q	R
T	N	J	B	V	U	H	S	Y

S	T	U	V	W	X	Y	Z
W	C	A	P	Z	Q	G	X

OMIVC. OKCEUV VIIFIF.

WHG EV UAY BEFWC.

RIOFIF LUY O FYEVN.

MINISTRY OF FOOD

RATION BOOK

1944-1945

Surname.....

Other Names.....

Investigate the food shop.

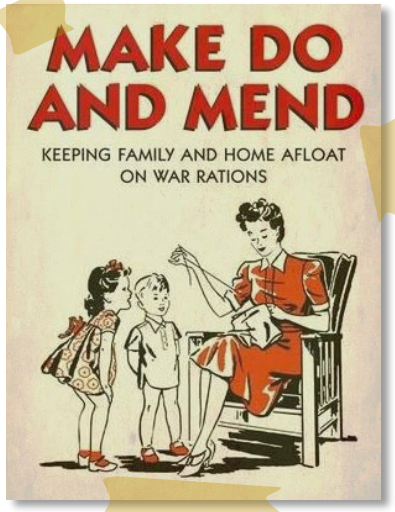

What items would you ***not*** have been able to buy even if you had enough coupons?

Down 'Memory Lane'

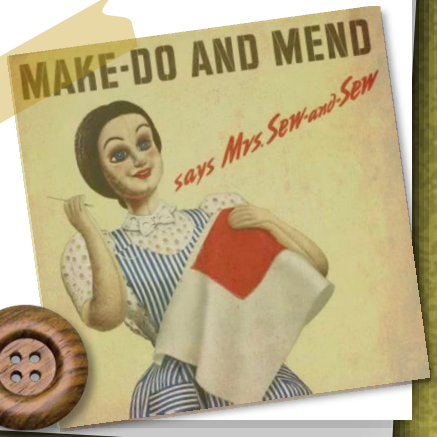

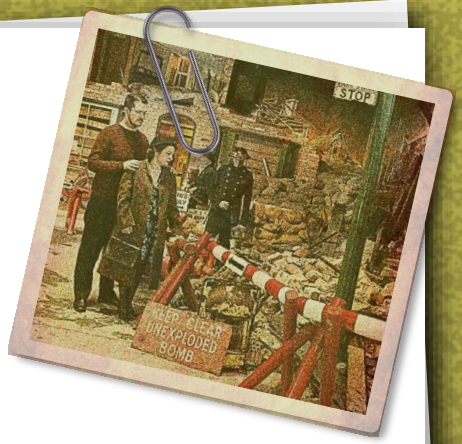

What evidence can you find of 'MAKE DO AND MEND' relating to a couple's special day?

Describe the sights and the sounds of the London street.

What can you see?

Sit down and close your eyes.
What can you hear?

Why might it be dangerous to wait at the bus stop on this street in London?